How Many

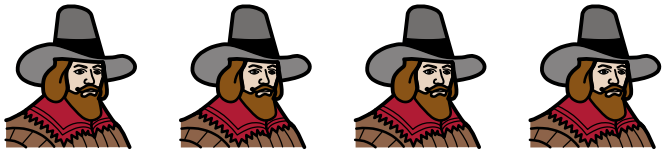

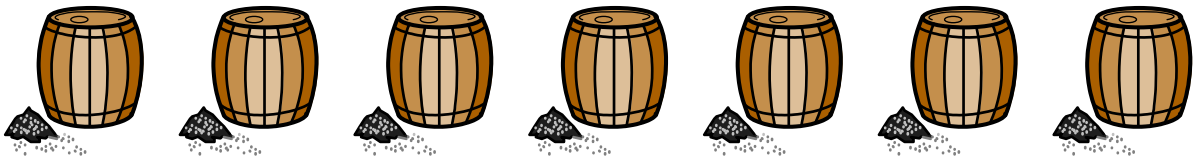

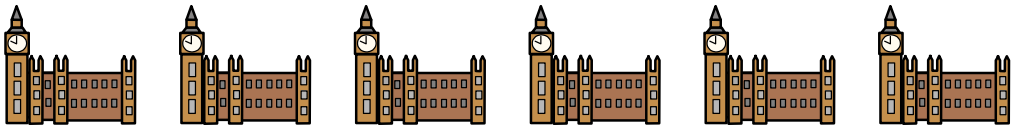

1	2	3	4	5	6	7	8	9	10

Widgit Symbols © Widgit Software Ltd 2002 - 2023 www.widgit.com

How Many

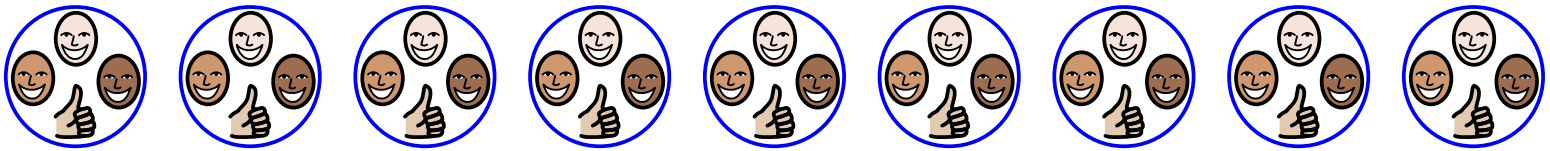

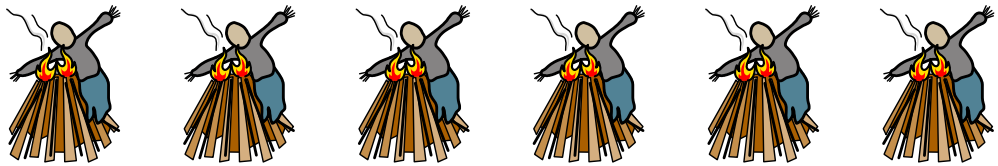

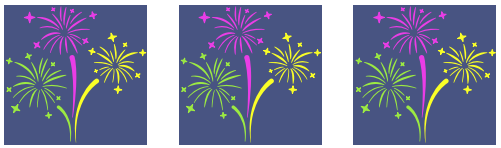

1	2	3	4	5	6	7	8	9	10

Widgit Symbols © Widgit Software Ltd 2002 - 2023 www.widgit.com

How Many

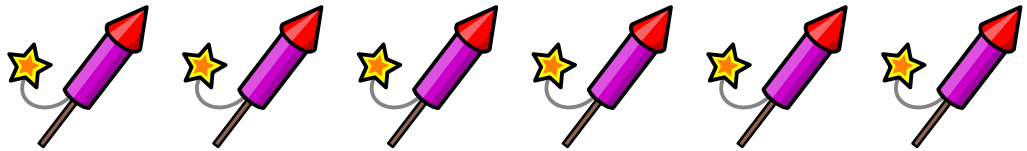

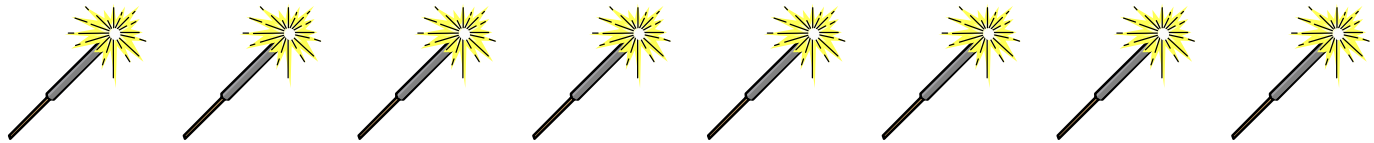

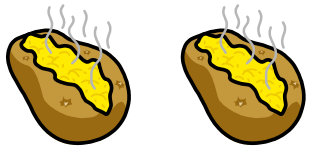

1	2	3	4	5	6	7	8	9	10

Widgit Symbols © Widgit Software Ltd 2002 - 2023 www.widgit.com